1 Doplňte do tabulky počet kostek v označených řadách.

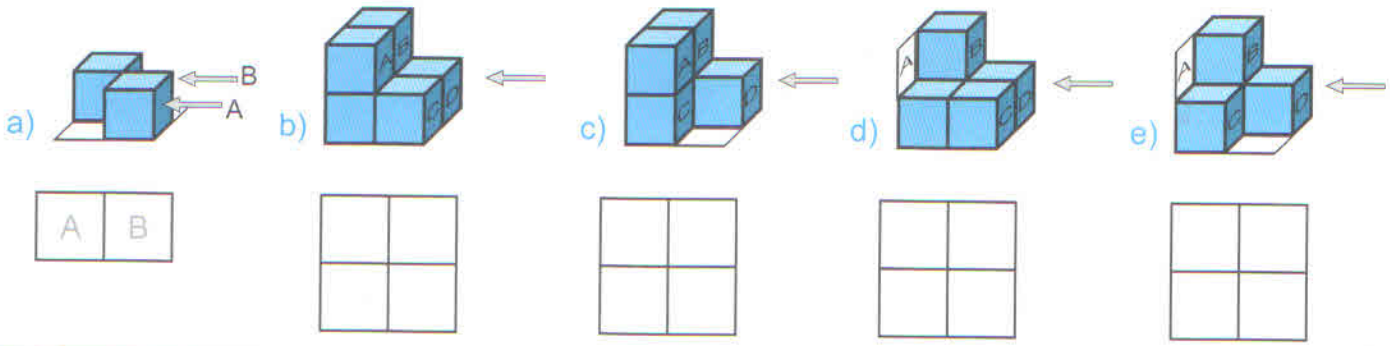

2 Do prázdných bílých políček doplňte chybějící počet teček.

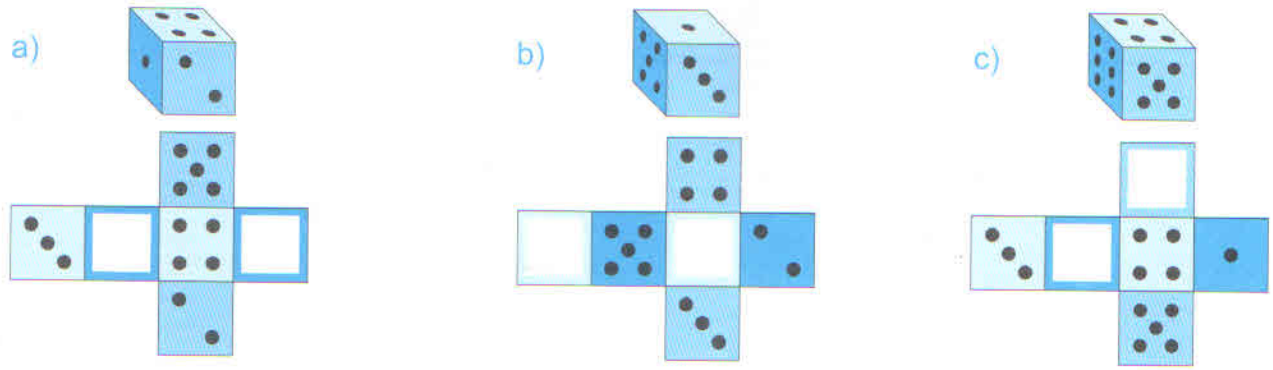

3 Doplňte do tabulky počet kostek v označených řadách. Do modrého políčka doplňte, z kolika kostek se stavba skládá.

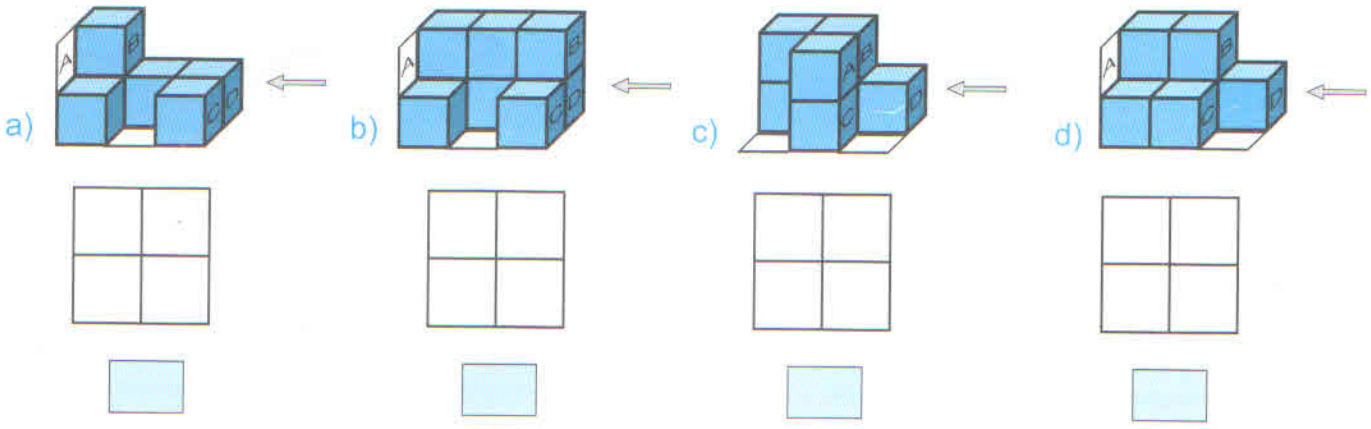

4 Do prázdných bílých políček doplňte chybějící počet teček.

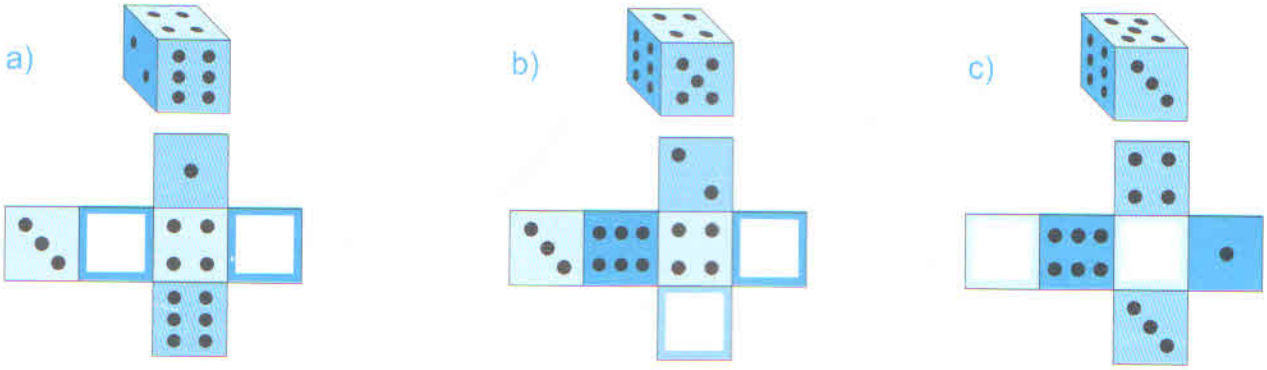

UČ. str. 44